Teacher Packet

Grado 2 Matemáticas

Paquete de actividades para el hogar del maestro

Este Paquete de actividades para el hogar incluye un conjunto de 22 problemas prácticos que están alineados con importantes conceptos de matemáticas en los que los estudiantes ya han trabajado durante este año.

Debido a que el grado de avance varía de un salón a otro, siéntase con la libertad de seleccionar las páginas que se alineen con los temas que sus estudiantes ya han cubierto.

El Paquete de actividades para el hogar incluye instrucciones para los padres que se pueden imprimir y enviar a casa.

Este es un Paquete de actividades para el hogar. La Guía del maestro incluye los mismos conjuntos de práctica que la versión del estudiante, con respuestas como referencia.

¡Mire los conceptos de Matemáticas del Grado 2 que cubre este paquete!

© 2020 Curriculum Associates, LLC. All rights reserved.

Grado 2 Conceptos de matemáticas cubiertos en este paquete

Concept *Concepto*	**Practice** *Práctica*	**Fluency and Skills Practice** *Fluidez y práctica de destrezas*	**Page** *Página*
Understanding Addition and Subtraction Strategies *Comprender estrategias de suma y resta*	1	Adding by Counting On and Making a Ten *(Contar hacia delante y formar una decena para sumar)*	**3**
	2	Using Doubles and Doubles Plus 1 *(Usar dobles y dobles más 1)*	**4**
	3	Counting On and Making a Ten to Subtract *(Contar hacia delante y formar una decena para restar)*	**5**
Understanding Addition and Subtraction Word Problems *Comprender problemas verbales de suma y resta*	4	Solving Take-Apart Word Problems *(Resolver problemas verbales para separar)*	**6**
	5	Solving Comparison Word Problems *(Resolver problemas verbales de comparación)*	**8**
	6	Ways to Solve Two-Step Problems *(Cómo resolver problemas de dos pasos)*	**9**
	7	Ways to Model Word Problems *(Cómo representar problemas verbales)*	**10**
Understanding Addition and Subtraction of Multi-Digit Numbers *Comprender suma y resta de números de varios dígitos*	8	Different Ways to Show Addition *(Diferentes maneras de mostrar la suma)*	**11**
	9	Subtracting by Adding Up *(Sumar para restar)*	**12**
	10	Subtracting by Regrouping *(Reagrupar para restar)*	**14**
	11	Strategies to Find a Missing Addend *(Estrategias para hallar un sumando que falta)*	**15**
Understanding Place Value Concepts and Regrouping *Comprender el valor posicional y la reagrupación*	12	Finding the Value of Three-Digit Numbers *(Hallar el valor de números de tres dígitos)*	**17**
	13	Writing Three-Digit Numbers *(Escribir números de tres dígitos)*	**18**
	14	Ways to Compare Three-Digit Numbers *(Cómo comparar números de tres dígitos)*	**20**
	15	Adding and Regrouping Ones *(Sumar y reagrupar unidades)*	**21**
	16	Adding and Regrouping Tens *(Sumar y reagrupar decenas)*	**22**
	17	Regrouping Tens to Ones *(Reagrupar decenas a unidades)*	**23**
	18	Regrouping Hundreds to Tens *(Reagrupar centenas a decenas)*	**24**
	19	Adding Four Two-Digit Numbers *(Sumar cuatro números de dos dígitos)*	**25**
Understanding Length *Comprender la longitud*	20	Measuring in Inches and Centimeters *(Medir en pulgadas y centrímetros)*	**26**
	21	Measuring in Inches and Feet *(Medir en pulgadas y pies)*	**28**
	22	Measuring in Centimeters and Meters *(Medir en centímetros y metros)*	**30**

© 2020 Curriculum Associates, LLC. All rights reserved.

Add.

1. $8 + 2 =$ 10
2. $8 + 3 =$ 11
3. $6 + 4 =$ 10
4. $6 + 8 =$ 14
5. $7 + 3 =$ 10
6. $7 + 5 =$ 12
7. $9 + 1 =$ 10
8. $9 + 6 =$ 15
9. $5 + 5 =$ 10
10. $5 + 8 =$ 13
11. $9 + 2 =$ 11
12. $2 + 9 =$ 11
13. $8 + 4 =$ 12
14. $4 + 8 =$ 12
15. $6 + 9 =$ 15
16. $6 + 7 =$ 13

17. Which strategy did you use to solve problem 11? Explain.

Answers will vary. Possible answer: I made a 10 with 9 + 1 and then added 1 more to get 11.

© 2020 Curriculum Associates, LLC. All rights reserved.

Add.

1. $4 + 4 =$ 8
2. $4 + 5 =$ 9
3. $6 + 6 =$ 12
4. $5 + 6 =$ 11
5. $7 + 7 =$ 14
6. $8 + 7 =$ 15
7. $9 + 9 =$ 18
8. $8 + 9 =$ 17
9. $5 + 5 =$ 10
10. $6 + 5 =$ 11
11. $8 + 8 =$ 16
12. $7 + 8 =$ 15

13. Which strategy did you use to solve problem 12? Explain why.

Answers will vary. Possible answer: I used the near doubles strategy. I used the double 8 + 8 = 16 and found 1 less to get 7 + 8 = 15.

© 2020 Curriculum Associates, LLC. All rights reserved.

Complete each set of equations.

1 $12 - 3 = \boxed{9}$

$3 + \boxed{9} = 12$

2 $14 - 5 = \boxed{9}$

$5 + \boxed{9} = 14$

3 $11 - 3 = \boxed{8}$

$3 + \boxed{8} = 11$

4 $15 - 7 = \boxed{8}$

$7 + \boxed{8} = 15$

5 $12 - \boxed{2} = 10$

$12 - 4 = \boxed{8}$

6 $13 - \boxed{3} = 10$

$13 - 6 = \boxed{7}$

7 $16 - \boxed{6} = 10$

$16 - 9 = \boxed{7}$

8 $15 - \boxed{5} = 10$

$15 - 9 = \boxed{6}$

9 In problem 6, how did you use your first answer to find your second answer?

Answers will vary. Possible answer: 13 − 3 = 10. So, to find 13 − 6, I needed to subtract 3 more from 10, and 3 less than 10 is 7.

© 2020 Curriculum Associates, LLC. All rights reserved.

Solve problems 1–6.

1 Hailey buys 9 potatoes. 4 potatoes are white. The rest are red. How many red potatoes are there? Show your work.

Student work will vary.

Solution ___5___ potatoes are red.

2 Levi has 17 pet fish. 7 of the fish are goldfish. The rest are mollies. How many fish are mollies? Show your work.

Student work will vary.

Solution ___10___ fish are mollies.

3 Ada wants to read 12 books over the summer. 5 books are stories about cats. The rest are stories about horses. How many books are stories about horses? Show your work.

Student work will vary.

Solution ___7___ books are stories about horses.

4 There are 16 chairs at a table. 7 students sit down. The rest of the chairs are empty. How many chairs are empty? Show your work.

Student work will vary.

Solution ___9___ chairs are empty.

© 2020 Curriculum Associates, LLC. All rights reserved.

5 Luis sees 14 dogs at the dog park. 6 of the dogs are small dogs. The rest of the dogs are big dogs. How many dogs are big? Show your work.

Student work will vary.

Solution ___8___ dogs are big.

6 Sadie has 20 crayons. She finds 8 crayons in her desk. The rest of the crayons are in her crayon box. How many crayons are in Sadie's crayon box? Show your work.

Student work will vary.

Solution ___12___ crayons are in the crayon box.

7 Which strategy did you use to solve problem 6? Explain why.

Answers will vary.

© 2020 Curriculum Associates, LLC. All rights reserved.

Solve problems 1–6. Show your work.

1 There are 4 fewer cats than dogs. There are 2 cats. How many dogs are there?

___6___ dogs

2 Trevor sees 8 red birds. He sees 5 more red birds than blue birds. How many blue birds does Trevor see?

Trevor sees ___3___ blue birds.

3 Anna has 7 baskets and some flowers. She has 5 fewer baskets than flowers. How many flowers does Anna have?

Anna has ___12___ flowers.

4 There are 14 coats and some hats. There are 6 more coats than hats. How many hats are there?

___8___ hats

5 There are 9 apples. There are 6 fewer apples than oranges. How many oranges are there?

___15___ oranges

6 Brynne has 13 books. She has 8 more books than games. How many games does Brynne have?

Brynne has ___5___ games.

© 2020 Curriculum Associates, LLC. All rights reserved.

Solve problems 1–6. Show your work.

1 Jack has 9 flowers to plant. He plants 2 flowers before lunch. Then he plants 3 more after lunch. How many flowers does Jack have left to plant?

Jack has ___4___ flowers left to plant.

2 There are 8 girls at the park. First, 5 girls go home. Then 6 more girls come to the park. How many girls are at the park now?

There are ___9___ girls at the park.

3 Bella paints 6 pictures on Monday and 8 pictures on Wednesday. Then she paints 3 more pictures on Friday. How many pictures does Bella paint this week?

Bella paints ___17___ pictures this week.

4 Ali puts 12 books in a box. She takes 4 books out of the box. Then she puts 6 books in the box. How many books are in the box now?

There are ___14___ books in the box.

5 Lucas has 5 crayons. His sister gives him 6 more. Then he gives 4 to a friend. How many crayons does Lucas have now?

Lucas has ___7___ crayons.

6 Miss Brady puts 15 pencils in her desk. Then she takes out 9 pencils. After school she puts 5 pencils back in her desk. How many pencils are in Miss Brady's desk now?

There are ___11___ pencils in the desk.

© 2020 Curriculum Associates, LLC. All rights reserved.

Solve problems 1–6. Show your work.

1 Tony has 37 building blocks. Then he buys more blocks. Now he has 51 blocks. How many blocks does Tony buy?

Tony buys ___14___ blocks.

2 There are some chairs in the art room. Mrs. Lopez brings in 16 more chairs. Now there are 42 chairs. How many chairs were in the room at the start?

There were ___26___ chairs in the room at the start.

3 Jen has some buttons. She gets 23 more buttons from her mom. Now she has 65 buttons. How many buttons did Jen have to begin with?

Jen had ___42___ buttons to begin with.

4 Colby packs 31 boxes in one day. He packs 12 boxes in the morning and some boxes after lunch. How many boxes does Colby pack after lunch?

Colby packs ___19___ boxes after lunch.

5 Ayanna reads 26 pages of her book at school. Later she reads more pages at home. Now she has read 54 pages. How many pages does Ayanna read at home?

Ayanna reads ___28___ pages at home.

6 The camp has some tents. Campers set up 42 more tents. Now the camp has 60 tents. How many tents did the camp have to begin with?

The camp had ___18___ tents to begin with.

© 2020 Curriculum Associates, LLC. All rights reserved.

Find the sums and missing addends.

1. $30 + 7 + 50 + 3 =$ 90
2. $37 + 53 =$ 90
3. $20 + 8 + 40 + 2 =$ 70
4. $28 + 42 =$ 70
5. $60 + 6 + 10 + 4 =$ 80
6. $66 + 14 =$ 80
7. $40 + 5 + 40 + 5 =$ 90
8. $45 +$ 45 $= 90$
9. $30 + 9 + 20 + 1 =$ 60
10. 39 $+ 21 = 60$
11. $20 + 4 + 60 + 6 =$ 90
12. $24 +$ 66 $= 90$
13. $40 + 3 + 30 + 7 =$ 80
14. 43 $+ 37 = 80$

15. How does the information in problem 9 help you solve problem 10?

Answers may vary. Sample answer: I know the sums of problems 9 and 10 are 60. problem 10 has the addend 21 as does problem 9 (20 + 1), so I know that by adding the first two addends of Problem 9, I will get the missing addend in problem 10.

© 2020 Curriculum Associates, LLC. All rights reserved.

Subtract.
Possible solutions:

1 50 − 29 = ?

29 + 20 = 49

49 + 1 = 50

20 + 1 = 21

50 − 29 = 21

2 71 − 45 = ?

45 + 5 = 50

50 + 20 = 70

70 + 1 = 71

5 + 20 + 1 = 26

71 − 45 = 26

3 80 − 41 = ?

41 + 30 = 71

71 + 9 = 80

30 + 9 = 39

80 − 41 = 39

4 63 − 28 = ?

28 + 30 = 58

58 + 2 = 60

60 + 3 = 63

30 + 2 + 3 = 35

63 − 28 = 35

5 43 − 28 = ?

28 + 2 = 30

30 + 10 = 40

40 + 3 = 43

2 + 10 + 3 = 15

43 − 28 = 15

6 95 − 65 = ?

65 + 30 = 95

95 − 65 = 30

© 2020 Curriculum Associates, LLC. All rights reserved.

7 65 − 39 = ?

39 + 20 = 59

59 + 1 = 60

60 + 5 = 65

20 + 1 + 5 = 26

65 − 39 = 26

8 47 − 15 = ?

15 + 5 = 20

20 + 20 = 40

40 + 7 = 47

5 + 20 + 7 = 32

47 − 15 = 32

9 75 − 28 = ?

28 + 40 = 68

68 + 2 = 70

70 + 5 = 75

40 + 2 + 5 = 47

75 − 28 = 47

10 54 − 12 = ?

12 + 8 = 20

20 + 30 = 50

50 + 4 = 54

30 + 8 + 4 = 42

54 − 12 = 42

13 How did you decide what to add first? Then how did you get the answer?

Answers will vary. Possible answer: I either added enough to get up to the next tens number or I added a number of tens to the first number. Then I kept adding more until I reached the number I was subtracting from. I combined all the parts I added to get the difference.

© 2020 Curriculum Associates, LLC. All rights reserved.

Circle all the problems where you can regroup a ten to help subtract. Then solve the circled problems.

1. 32 − 16 = 16
2. 48 − 15 =
3. 57 − 25 =
4. 63 − 39 = 24
5. 76 − 26 =
6. 82 − 37 = 45
7. 38 − 28 =
8. 53 − 44 = 9
9. 42 − 25 = 17
10. 96 − 40 =
11. 92 − 56 = 36
12. 65 − 23 =
13. 86 − 19 = 67
14. 59 − 33 =
15. 77 − 48 = 29
16. 62 − 27 = 35

17. How did you know which problems to circle?

Answers will vary.
Possible answer: I look at the ones place. If the digit in the ones place in the top number is less than the digit in the ones place in the bottom number, I need to regroup a ten.

18. Check one of your answers by solving it using a different strategy. Show your work.

Answers will vary.

© 2020 Curriculum Associates, LLC. All rights reserved.

Solve.

1 35 + 10 = 45
35 + 20 = 55
35 + 25 = 60

2 24 + 10 = 34
24 + 40 = 64
24 + 44 = 68

3 42 + 10 = 52
42 + 40 = 82
42 + 45 = 87

4 51 + 10 = 61
51 + 20 = 71
51 + 25 = 76

5 26 + 10 = 36
26 + 40 = 66
26 + 43 = 69

6 58 + 2 = 60
58 + 12 = 70
58 + 13 = 71

7 39 + 1 = 40
39 + 31 = 70
39 + 36 = 75

8 27 + 3 = 30
27 + 33 = 60
27 + 38 = 65

9 44 + 10 = 54
44 + 20 = 64
44 + 23 = 67

10 69 + 1 = 70
69 + 21 = 90
69 + 24 = 93

© 2020 Curriculum Associates, LLC. All rights reserved.

11 33 + 10 = 43
33 + 40 = 73
33 + 43 = 76

12 48 + 2 = 50
48 + 32 = 80
48 + 37 = 85

13 26 + 44 = 70
32 + 29 = 61
49 + 46 = 95

14 57 + 26 = 83
34 + 33 = 67
28 + 25 = 53

15 62 + 23 = 85
41 + 55 = 96
53 + 24 = 77

16 19 + 56 = 75
43 + 44 = 87
68 + 31 = 99

17 Explain how the strategy to solve problem 5 is different from the strategy used to solve problem 6.

Answers may vary. Possible answer: To solve problem 5, I first added tens then added on the ones. To solve problem 6, I first added ones to the nearest ten then added tens.

18 Explain the strategy you used to solve the first part of problem 14.

Answers may vary. Possible answer: First I added 3 to 57 to get to the nearest ten, 60. Then I added 20 to 60 which equals 80. Finally, I added 3 to get to 83. So 3 + 20 + 3 = 26.

© 2020 Curriculum Associates, LLC. All rights reserved.

The answers are mixed up at the bottom of the page. Cross out the answers as you complete the problems.

1 300 + 50 + 1 = 351

2 2 hundreds + 6 tens + 7 ones = 267

3 400 + 20 + 6 = 426

4 400 + 60 + 2 = 462

5 600 + 40 + 2 = 642

6 5 hundreds + 1 ten + 3 ones = 513

7 3 hundreds + 7 tens + 5 ones = 375

8 500 + 20 + 6 = 526

9 200 + 8 = 208

10 2 hundreds + 8 tens + 0 ones = 280

11 600 + 70 + 1 = 671

12 6 hundreds + 0 tens + 7 ones = 607

13 400 + 70 + 6 = 476

14 2 hundreds + 3 tens + 3 ones = 233

15 3 hundreds + 2 tens + 3 ones = 323

16 3 hundreds + 3 tens + 2 ones = 332

Answers:

233	607	476	323	267	671
426	513	526	208	642	462
332	375	280	351		

© 2020 Curriculum Associates, LLC. All rights reserved.

Write the number using only digits.

1. one hundred sixty-four ___164___
2. six hundred fifty-two ___652___
3. three hundred twelve ___312___
4. two hundred sixty-one ___261___
5. two hundred five ___205___
6. five hundred nineteen ___519___

Write the number using only digits.

7. $100 + 10 + 6$ ___116___
8. $500 + 4$ ___504___
9. $300 + 40 + 5$ ___345___
10. $300 + 50 + 4$ ___354___
11. $400 + 60$ ___460___
12. $500 + 40$ ___540___

© 2020 Curriculum Associates, LLC. All rights reserved.

Write the number as a sum of hundreds, tens, and ones. Then write the number using words.

13 522 — 500 + 20 + 2

five hundred twenty-two

14 435 — 400 + 30 + 5

four hundred thirty-five

15 218 — 200 + 10 + 8

two hundred eighteen

16 310 — 300 + 10

three hundred ten

17 Explain how problem 8 is the same and different from problem 12.

Answers will vary. Possible answer: Both 504 and 540 have 5 hundreds, but 504 has 0 tens and 4 ones and 540 has 4 tens and 0 ones.

© 2020 Curriculum Associates, LLC. All rights reserved.

Compare the numbers in each problem two different ways.

1 Compare 250 and 200.

200 < 250 and
250 > 200

2 Compare 170 and 180.

170 < 180 and
180 > 170

3 Compare 346 and 325.

325 < 346 and
346 > 325

4 Compare 235 and 261.

235 < 261 and
261 > 235

5 Compare 424 and 453.

424 < 453 and
453 > 424

6 Compare 833 and 824.

824 < 833 and
833 > 824

7 Compare 637 and 682.

637 < 682 and
682 > 637

8 Compare 362 and 326.

326 < 362 and
362 > 326

9 Compare 531 and 513.

513 < 531 and
531 > 513

10 Compare 714 and 741.

714 < 741 and
741 > 714

11 Compare 468 and 486.

468 < 486 and
486 > 468

12 Compare 967 and 959.

959 < 967 and
967 > 959

13 What strategies did you use to compare the numbers?

Answers will vary.

© 2020 Curriculum Associates, LLC. All rights reserved.

The answers are mixed up at the bottom of the page.
Cross out the answers as you complete the problems.

1 635 + 321 = **956**

2 439 + 154 = **593**

3 336 + 123 = **459**

4 825 + 166 = **991**

5 512 + 336 = **848**

6 246 + 348 = **594**

7 772 + 109 = **881**

8 347 + 314 = **661**

9 483 + 208 = **691**

10 225 + 224 = **449**

11 548 + 406 = **954**

12 475 + 515 = **990**

13 273 + 211 = **484**

14 728 + 253 = **981**

15 627 + 263 = **890**

Answers:

449	594	881	956	691
484	661	890	991	593
954	848	990	459	981

© 2020 Curriculum Associates, LLC. All rights reserved.

Look at the hundreds digits in each problem. Circle those that will have a sum greater than 500. Then find the exact sums of only the problems you circled.

1 435 + 283 = 718

2 205 + 113 =

3 586 + 130 = **716**

4 378 + 343 = **721**

5 186 + 175 =

6 476 + 234 = **710**

7 152 + 169 =

8 214 + 225 =

9 362 + 556 = **918**

10 481 + 262 = **743**

11 145 + 239 =

12 347 + 133 =

13 286 + 644 = **930**

14 267 + 174 =

15 383 + 319 = **702**

16 How do you know that 361 + 283 is greater than 500 without finding the sum?

Answers will vary. Possible answer: I know the sum will be greater than 500 because I can see that three hundreds plus two hundreds is already five hundreds. The sum of the tens and ones will make the total sum greater than 500.

© 2020 Curriculum Associates, LLC. All rights reserved.

Circle all the problems where you must regroup a ten to subtract the ones. Then find the differences of only the problems you circled.

1 875 − 646 = 229

2 478 − 226 =

3 692 − 437 = **255**

4 345 − 224 =

5 761 − 338 = **423**

6 514 − 402 =

7 953 − 821 =

8 474 − 156 = **318**

9 320 − 210 =

10 663 − 425 = **238**

11 619 − 308 =

12 847 − 628 = **219**

13 736 − 517 = **219**

14 563 − 249 = **314**

15 375 − 163 =

16 How can you tell by looking at the problem if you need to regroup a ten to subtract the ones?

Answers will vary. Possible answer: When I look at the ones place, if the ones digit in the top number is less than the ones digit in the bottom number, then I will need to regroup.

© 2020 Curriculum Associates, LLC. All rights reserved.

The answers are mixed up at the bottom of the page.
Cross out the answers as you complete the problems.

1 816 − 432 = **384**

2 927 − 563 = **364**

3 506 − 315 = **191**

4 448 − 160 = **288**

5 743 − 471 = **272**

6 476 − 293 = **183**

7 628 − 236 = **392**

8 961 − 470 = **491**

9 527 − 256 = **271**

10 347 − 154 = **193**

11 835 − 285 = **550**

12 624 − 382 = **242**

13 329 − 170 = **159**

14 465 − 195 = **270**

15 519 − 378 = **141**

Answers:

193	242	191	384	272
364	271	491	288	392
183	141	550	159	270

© 2020 Curriculum Associates, LLC. All rights reserved.

Find the sum. Show your work.

1 29 + 34 + 21 + 36

50 + 70

120

2 45 + 38 + 62 + 15

160

3 17 + 36 + 43 + 74

170

4 55 + 49 + 71 + 15

190

5 32 + 24 + 68 + 46

170

6 27 + 19 + 33 + 81

160

7 32 + 13 + 29 + 35

109

8 53 + 74 + 13 + 44

184

9 24 + 12 + 74 + 68

178

10 92 + 37 + 71 + 14

214

11 Explain how you found the answer to problem 8.

Answers will vary. Possible answer: I broke each number into tens and ones. Then I added the ones: 3 + 4 + 3 + 4 = 14. Next, I added the tens: 50 + 70 + 10 + 40 = 170. Finally, I added 170 + 14 to get 184.

© 2020 Curriculum Associates, LLC. All rights reserved.

1

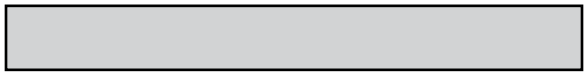

Use a ruler to measure the length of the piece of tape in inches.

What is the length of the tape? ___3___ inches

2

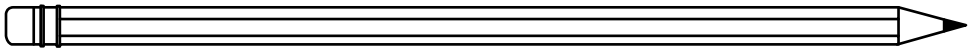

Use a ruler to measure the length of the pencil in inches.

What is the length of the pencil? ___5___ inches

3

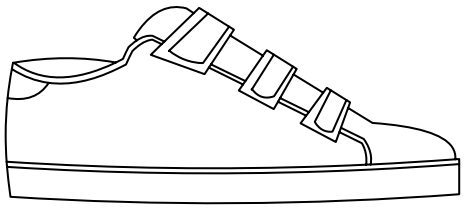

Use a ruler to measure the length of the shoe in centimeters.

What is the length of the shoe? ___6___ centimeters

4

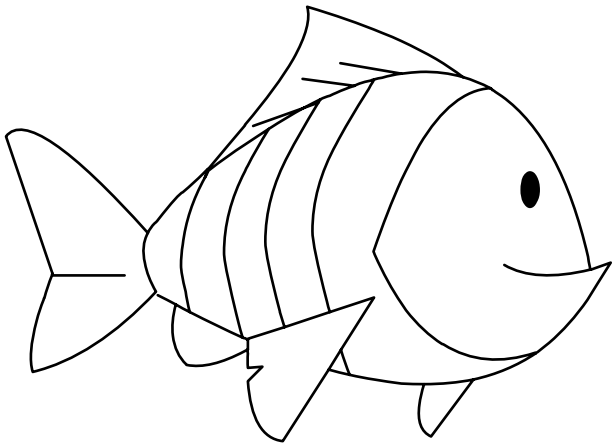

Use a ruler to measure the length of the fish in centimeters.

What is the length of the fish? ___8___ centimeters

© 2020 Curriculum Associates, LLC. All rights reserved.

5 Use a ruler to measure the length of the string in both inches and centimeters.

What is the length of the string in inches? 2 inches

What is the length of the string in centimeters? 5 centimeters

6 Use a ruler to measure the length of the rectangle in both inches and centimeters.

What is the length of the rectangle in inches? 4 inches

What is the length of the rectangle in centimeters? 10 centimeters

7 For problem 6, did you write different numbers for the length in inches and the length in centimeters? Explain.

Yes. Answers will vary. Possible answer: The length of the rectangle is 4 inches and 10 centimeters long. Centimeters are smaller units than inches, so when you measure something in inches and centimeters, there are more centimeters than inches.

© 2020 Curriculum Associates, LLC. All rights reserved.

1 Circle the objects that are easier to measure with an inch ruler.
Underline the objects that are easier to measure with a yardstick.

a bike a leaf a table

a book a sticker

2 Circle the objects that are easier to measure with an inch ruler.
Underline the objects that are easier to measure with a yardstick.

a window a cracker a tent

a marker a blanket

3

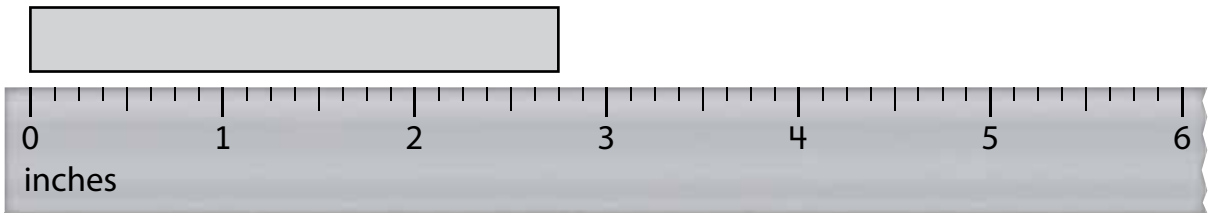

What is the length of the rectangle to the nearest inch?

The rectangle is about ___3___ inches long.

© 2020 Curriculum Associates, LLC. All rights reserved.

4

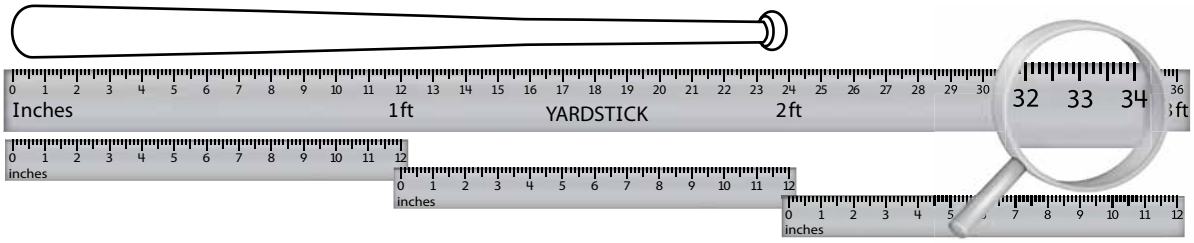

What is the length of the baseball bat to the nearest foot?

The baseball bat is about ___2___ feet long.

5

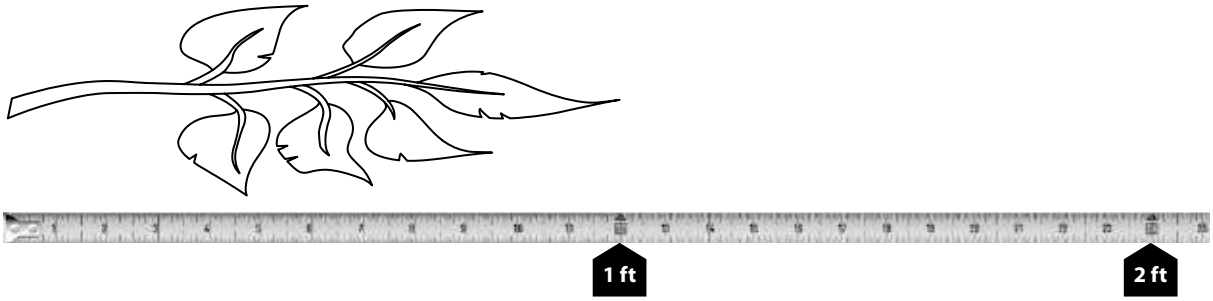

What is the length of the branch to the nearest foot?

The branch is about ___1___ foot long.

© 2020 Curriculum Associates, LLC. All rights reserved.

1 Circle the objects that are easier to measure with a centimeter ruler.
Underline the objects that are easier to measure with a meter stick.

a rug a mitten a pool

a bee a shell

2 Circle the objects that are easier to measure with a centimeter ruler.
Underline the objects that are easier to measure with a meter stick.

a porch a spoon

a watch a bus a lunch bag

3

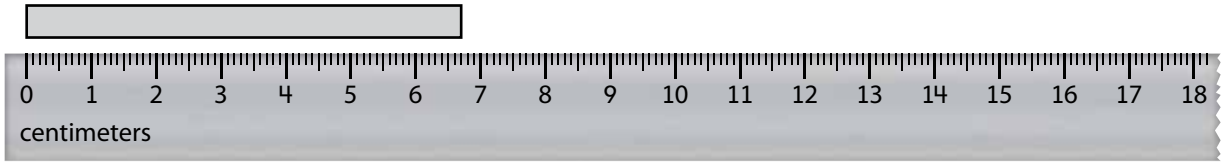

What is the length of the tape to the nearest centimeter?

The tape is about ___7___ centimeters long.

© 2020 Curriculum Associates, LLC. All rights reserved.

4

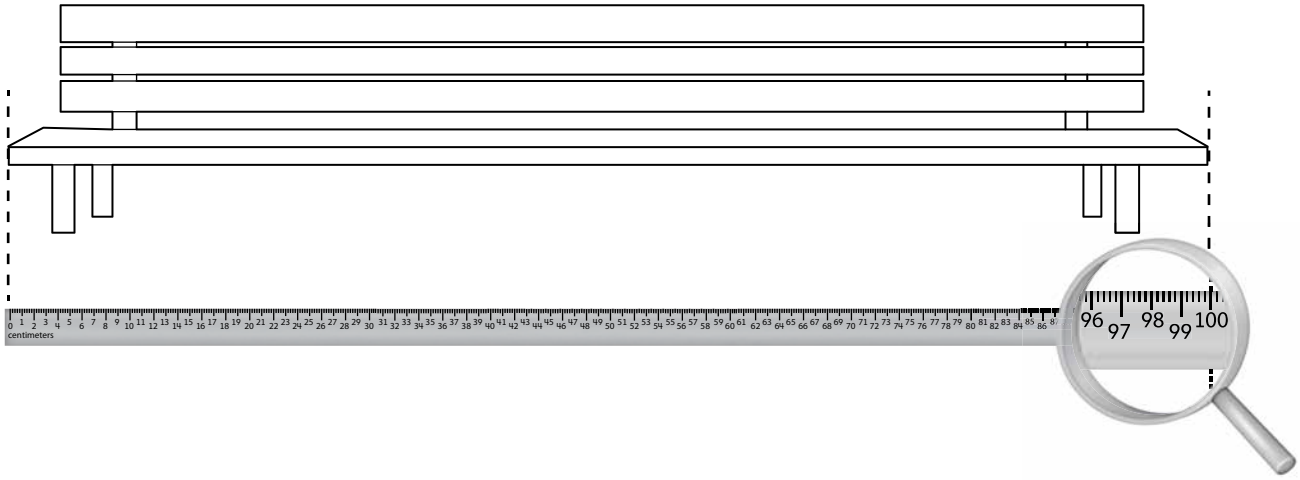

What is the length of the bench to the nearest meter?

The bench is about ___1___ meter long.

5

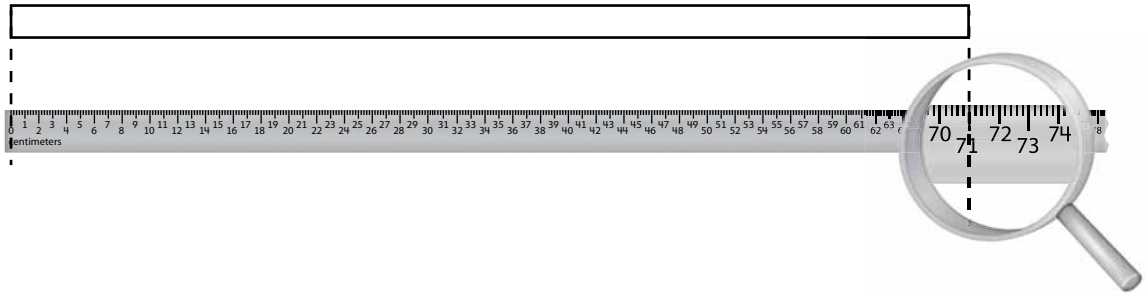

What is the length of the rectangle to the nearest centimeter?

The rectangle is about ___71___ centimeters long.

© 2020 Curriculum Associates, LLC. All rights reserved.